Name Date

Division

♦♦♦♦♦♦♦♦♦♦♦♦♦♦♦♦♦♦♦♦	20 ÷ 2 =
♦♦♦♦♦♦♦♦♦♦♦♦♦♦♦♦♦♦	18 ÷ 3 =
♦♦♦♦♦♦♦♦♦♦♦♦♦♦♦♦	16 ÷ 4 =
♦♦♦♦♦♦♦♦♦♦♦♦♦♦♦	15 ÷ 3 =
♦♦♦♦♦♦♦♦♦♦♦♦♦♦	14 ÷ 2 =
♦♦♦♦♦♦♦♦♦♦♦♦	12 ÷ 3 =
♦♦♦♦♦♦♦♦♦♦	10 ÷ 5 =

www.worksheetfun.com
Copyright ©2008 worksheetfun.com. All rights reserved